Çalışmayı Online Çözmek İçin Tıklayınız.

A	1	5	9	13
B	2	6	10	14
C	3	7	11	15
D	4	8	12	16

B + C = ?

A	B	C	D
13	14	15	16

A	1	5	9	13
B	2	6	10	14
C	3	7	11	15
D	4	8	12	16

B + C = ?

A	B	C	D
13	14	15	16

A	1	5	9	13
B	2	6	10	14
C	3	7	11	15
D	4	8	12	16

A + C = ?

A	B	C	D
13	14	15	16

	♥	★	●	■
A	1	5	9	13
B	2	6	10	14
C	3	7	11	15
D	4	8	12	16

★ A + ■ A = ?

A	B	C	D
15	16	17	18

A	1	5	9	13
B	2	6	10	14
C	3	7	11	15
D	4	8	12	16

D + A = ?

A	B	C	D
8	9	10	11

A	1	5	9	13
B	2	6	10	14
C	3	7	11	15
D	4	8	12	16

A + D = ?

A	B	C	D
8	9	10	11

	♥	★	●	■
A	1	5	9	13
B	2	6	10	14
C	3	7	11	15
D	4	8	12	16

A + ♥ = ?

A	B	C	D
12	13	14	15

	♥	★	●	■
A	1	5	9	13
B	2	6	10	14
C	3	7	11	15
D	4	8	12	16

● A + ★ D = ?

A	B	C	D
15	16	17	18

	♥	★	●	■
A	1	5	9	13
B	2	6	10	14
C	3	7	11	15
D	4	8	12	16

♥B + ●C + ★A = ?

A	B	C	D
15	16	17	18

	♥	★	●	■
A	1	5	9	13
B	2	6	10	14
C	3	7	11	15
D	4	8	12	16

♥D + ●A + ★B = ?

A	B	C	D
17	18	19	20